Name _____

Practice **10-1**

Solid Figures

Name the solid figure.

1. 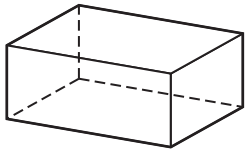

_____

2. 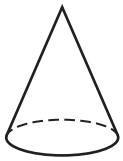

_____

3. 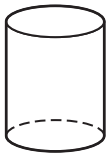

_____

4. 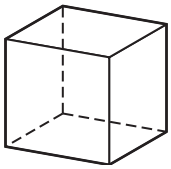

_____

5. 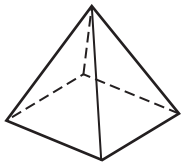

_____

6. 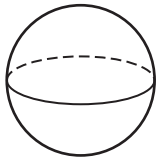

_____

Name the solid figure that each object looks like.

7. 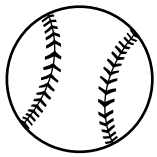

_____

8. 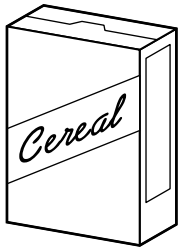

_____

9. 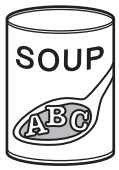

_____

10. 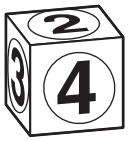

_____

11.

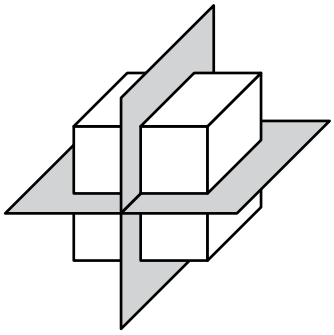

Reasoning What solid figures would you get if you cut a cube as shown? _____

12.

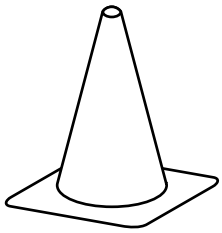

What solid figure does this figure most resemble?

A Cylinder **B** Cone **C** Pyramid **D** Sphere

© Pearson Education, Inc. 3